Make tally charts

1 Draw tally marks to represent each number.

a) 5 ☐

b) 10 ☐

c) 4 ☐

d) 16 ☐

2

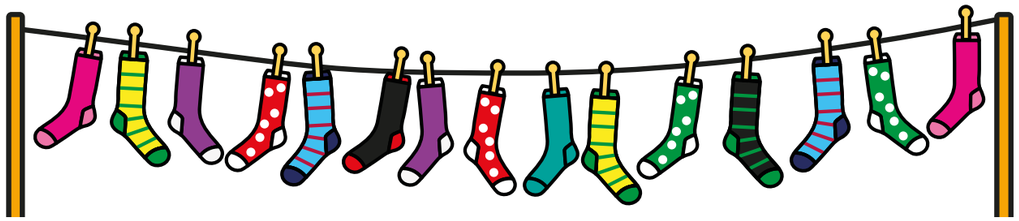

There are some socks on a washing line.

The socks are spotty, stripy or plain.

Complete the tally chart.

Sock	Tally
spotty	
stripy	
plain	

3

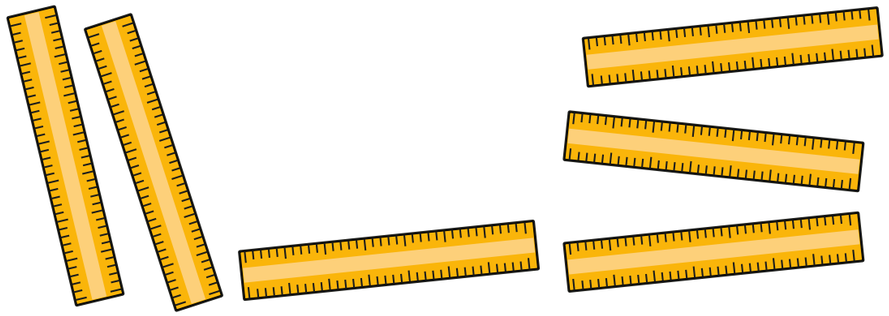

Class 2 tally the number of pencils, rubbers and rulers they have.

Item	Tally
pencils	IIII
rubbers	~~IIII~~ IIII
rulers	~~IIII~~ I

Draw the items. The rulers have been drawn for you.

© White Rose Maths 2019

4

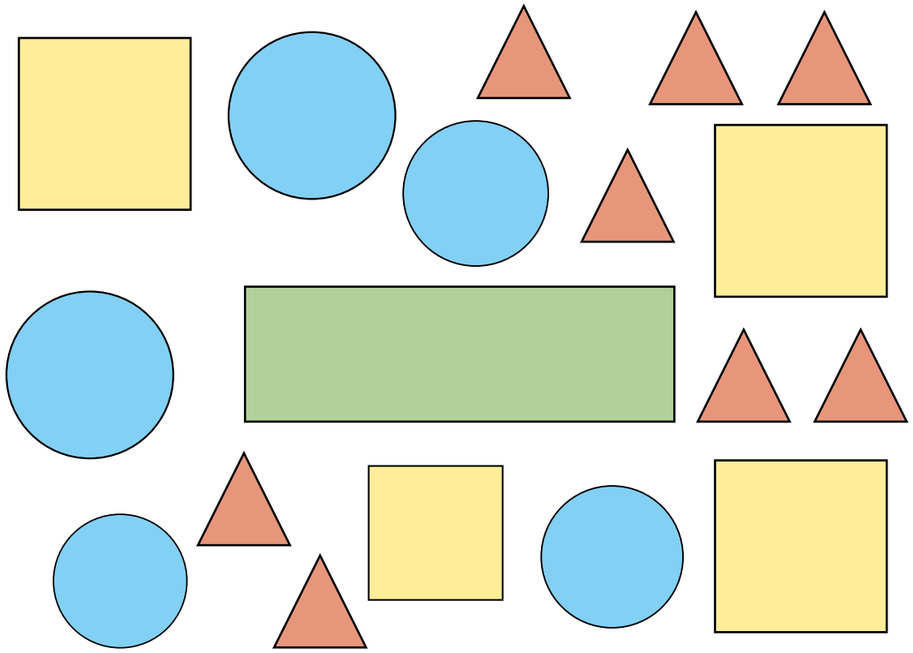

Here are some shapes.

a) Complete the tally chart to show how many of each shape there are.

Shape	Tally	Total

b) How did you do the tallying?
Compare with a partner.

5 Whitney, Teddy and Jack tally how many jumps they can do in a minute.

Jumps	Tally	Total
Whitney	~~IIII~~ I	
Teddy	IIIIIIII	
Jack	IIII	

a)

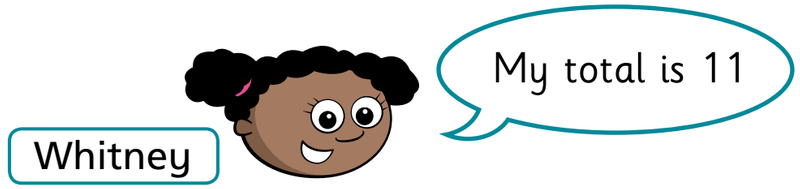

Do you agree with Whitney? _____

Explain your reasons.

b) How could Teddy's tallying be improved?

_____

6 Make a tally chart for a topic of your choice.

Compare answers with a partner.

© White Rose Maths 2019