Ratio and proportion problems

1

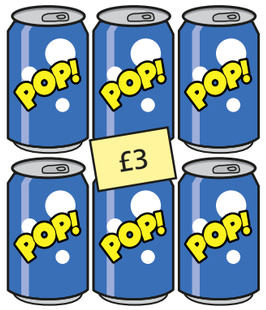

Whitney buys 6 cans of lemonade for £3

a) How much do 12 cans cost? £6

b) How much do 3 cans cost? £1.50

c) How much do 15 cans cost? £7.50

2 The ratio of red to green grapes in a bowl is 3 : 1

a) Explain what this means.

For every 3 red grapes there is a green grape.

b) There are 12 more red grapes than green grapes.

What is the total number of grapes in the bowl?

24

3 Amir is making some chocolate chip biscuits.

He has this list of ingredients to make 6 biscuits.

Chocolate chip biscuits (makes 6)

120 g butter
72 g sugar
180 g plain flour
60 g chocolate chips

a) How much of each ingredient does Amir need to make 2 biscuits?

butter 40 g plain flour 60 g

sugar 24 g chocolate chips 20 g

b) How much of each ingredient does Amir need to make 10 biscuits?

butter 200 g plain flour 300 g

sugar 120 g chocolate chips 100 g

c) Amir has 240 g of chocolate chips.

What is the maximum number of biscuits he can make?

© White Rose Maths 2019

4 Dexter has some 20p and 50p coins in a jar.

For every three 20p coins he has one 50p coin.

There are 12 coins in the jar in total.

How much money is in the jar?

1·20 | 20 20 20 50 — 4

2·40 | 20 20 20 50 — 8

3·60 | 20 20 20 50 — 12

£3·60

5 A drink is made using 3 parts orange juice to 2 parts lemonade.

Esther makes 1.2 litres of this drink.

How much orange juice does she need?

720 ml

6 Two shops sell the same cereal but in different-sized boxes.

Shop A	Shop B
500 g of cornflakes	750 g of cornflakes
£2.10	£3.30

Which shop is better value for money? Shop A

A = 750g = £3·15

Explain why.

B = 750g = £3·30

7

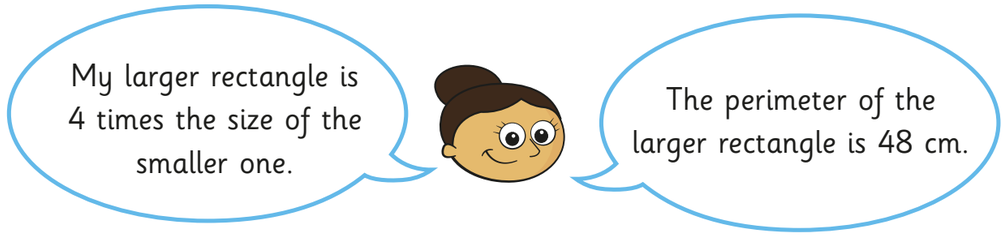

Dora draws two similar rectangles.

The length and width of both rectangles are even numbers.

What is the largest possible area for the small rectangle?

8 cm^2

8 Aisha has two boxes of sweets.

- In the first box, the ratio of red sweets to green sweets is 3 : 1
- In the second box, for every 2 orange sweets there are 3 yellow sweets.
- There is the same number of sweets in each box.
- There is the same number of sweets in each box.
- There are 12 yellow sweets in the second box.

How many sweets are in the first box?

1st ?

2nd 0 4 / 8 12 — 20

20

© White Rose Maths 2019