The Mystery of the Missing Pirate Treasure

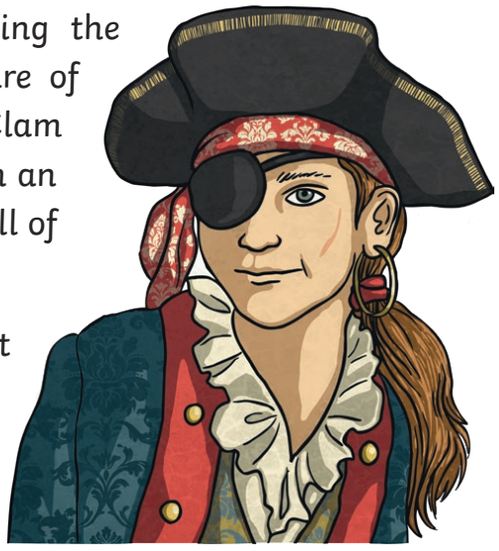

The pirates of the Jolly Jack have been searching the Caribbean for months looking for the lost treasure of the Crusty Clam. Legend has it that the Crusty Clam was damaged in a terrible storm and washed up on an island. In its hold was said to be a treasure chest full of gold, jewels and gems.

The Jolly Jack's captain, Olly Eyepatch, has thought of nothing but finding the lost treasure of the Crusty Clam. She has spent weeks searching through old pirate books and maps trying to find out which island the legendary treasure is buried on.

Can you help Olly Eyepatch and her pirate crew to solve the clues and find out which island the legendary treasure is buried on?

Good luck!

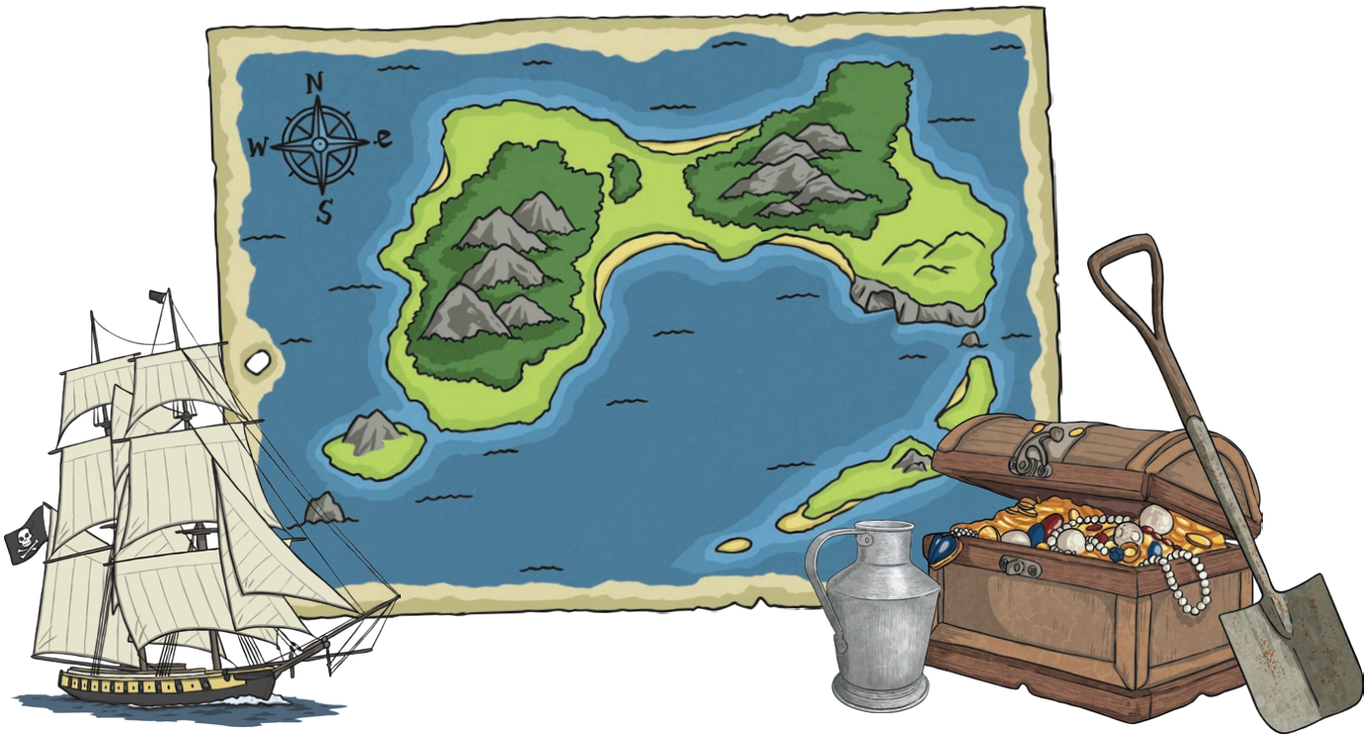

visit twinkl.com

Location	Highest point above sea level	Population	Distance	Location of the island's treasure caves
Albatross Cliffs Island	220m	17 246	251 miles	north
Barnacle Beach Island	575m	82 105	164 miles	south-west
Cutlass Creek Island	8m	6504	25 miles	north-east
Deserted Island	22m	19 995	39 miles	south-west
Fenny Bank Island	3m	11 785	156 miles	north-east
Grotto Island	314m	22 700	264 miles	east
Golden Ghost Island	307m	1687	189 miles	south-west
Helter-Skelter Island	689m	8452	65 miles	west
Kelpie Bay Island	64m	21 564	100 miles	south-east
Limpet Lookout Island	192m	8658	36 miles	south-west
Mermaid Mile Island	60m	1562	8 miles	north-west
Poison Reef Island	1m	12 092	154 miles	south
Ring of Rocks Island	218m	560	92 miles	north-west
Sinister Pool Island	562m	861	87 miles	south-east
Vulture Valley Island	258m	9027	98 miles	south-east
Whitewater Bay Island	452m	2929	58 miles	south-east

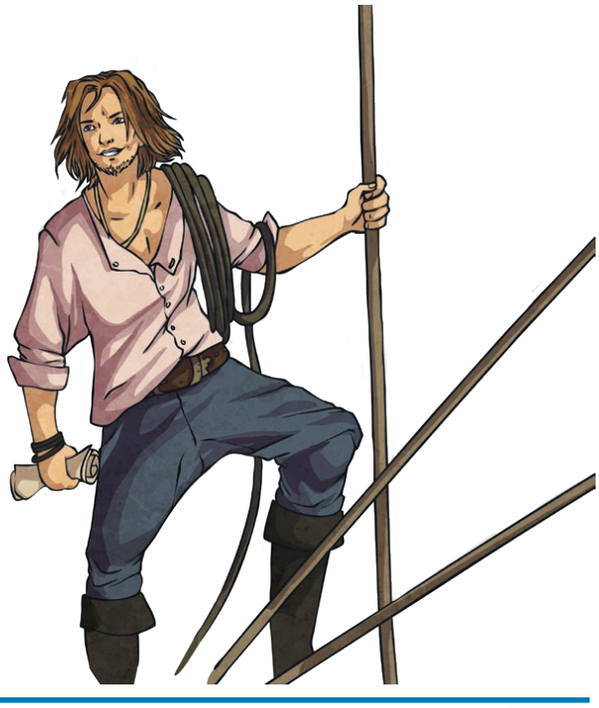

The buried treasure can be found on: _____

visit twinkl.com

Clue 1

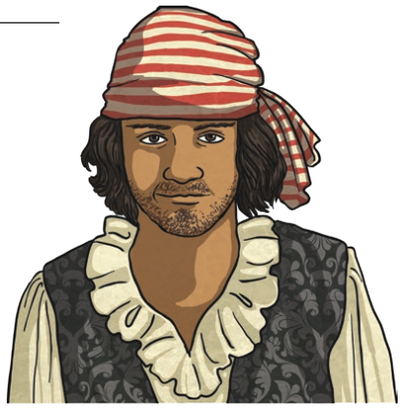

Check these maths calculations. If a calculation is right, put a tick. If it is wrong, put a cross.

Count up the number of ticks and crosses.

If there are more ticks than crosses, the buried treasure is more than 150 metres above sea level.

If there are more crosses than ticks, the buried treasure is less than 150 metres above sea level.

	Right ✓	Wrong ✗
32.6 - 21.52 = 11.8		✗
10.04 + 17.37 = 27.41	✓	
2.3 + 1.84 + 3.07 = 6.94		✗
95.32 - 26.86 = 68.46	✓	
1.257 + 15.682 = 16.939	✓	
68.72 - 39.562 = 29.162		✗
15.686 + 39.868 = 55.554	✓	
107.248 - 57.3 = 49.948	✓	
84.732 - 69.92 = 14.64		✗
Total	5	4

Clue 1: The buried treasure is more than 150 meters above sea level

visit twinkl.com

Clue 2

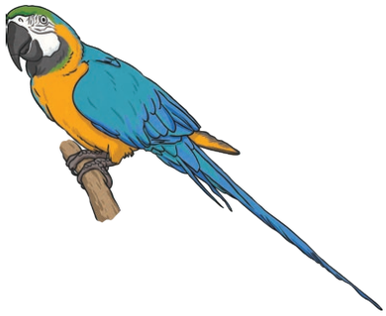

Use written methods of multiplication and division to solve these calculations. Colour the answers in the table below. Re-arrange the shaded words to find the second clue.

1. 18 × 36 = **648** 436 × 18 288 360 648	2. 756 ÷ 9 = **84** 084 9 ⟌ 756	3. 8.2 × 12 = **98.4** 8.2 12 16.4 820 984
4. 1024 ÷ 8 = **128** 0128 8 ⟌ 1024	5. 19 × 28 = **532** 728 × 19 252 280 532	6. 65 × 92 = **5980** 142 × 65 460 5520 5980

98.4 the	92.4 is more than	88 one thousand	540 six thousand
84 of the	532 population	640 five thousand	130 four thousand
648 island	128 is less than	5980 ten thousand	6980 three thousand

Clue 2: **The population of the island is less than ten thousand**

visit twinkl.com

Clue 3

Answer the questions about the tide on the mystery treasure island. Colour the answers in the table below. Re-arrange the shaded words to find the third clue.

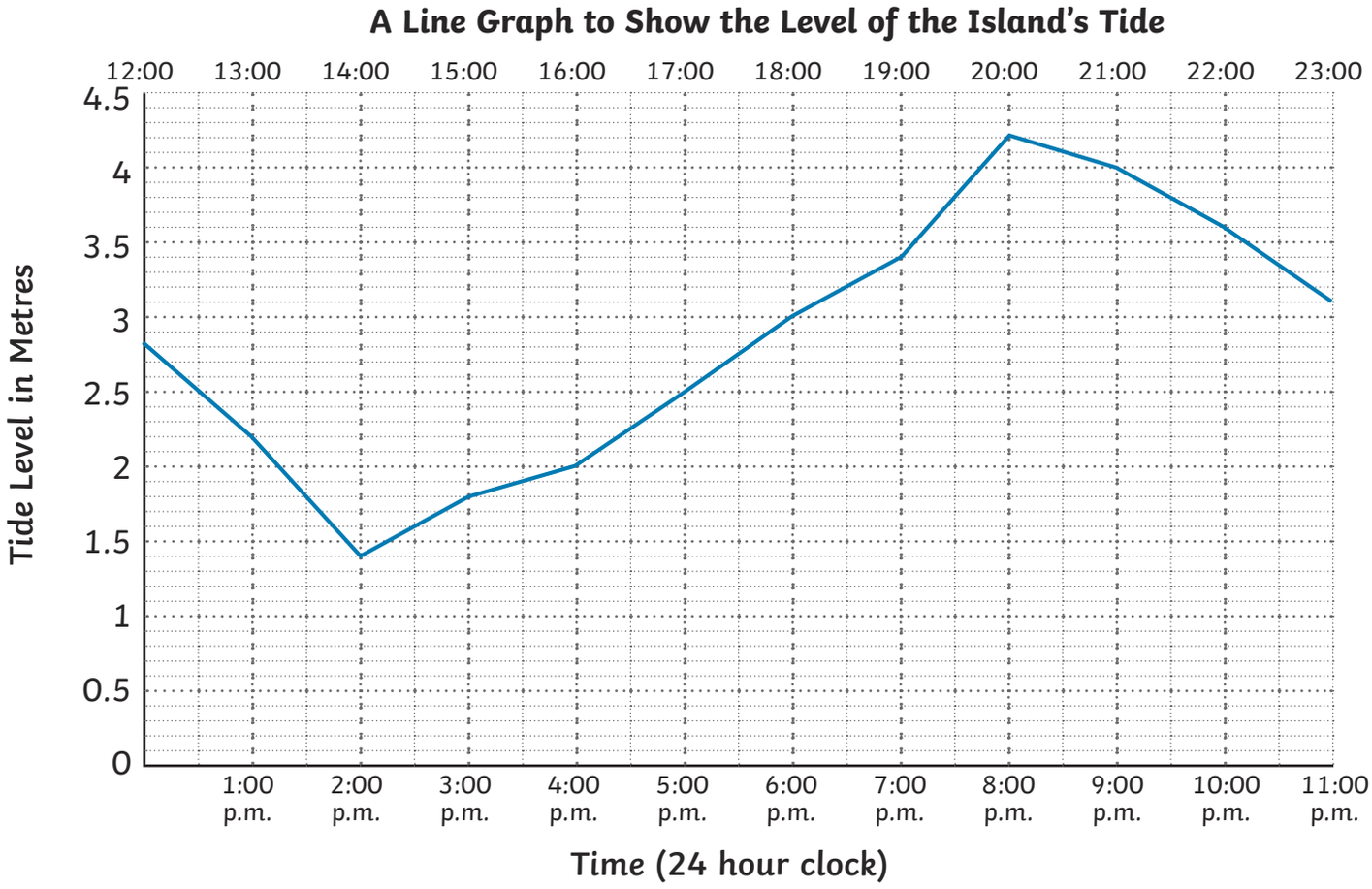

What is the height of the tide at 3:00 p.m. in the afternoon? **1.8 Meters**

How many hours did it take for the tide to change from its lowest level to its highest level? **6 hours**

What is the height of the tide at 7:00 p.m.? **3.4 metres**

By how many metres did the tide level change between 2:00 p.m. and 8:00 p.m.? **2.8 m**

By how many metres did the tide level change between 8:00 p.m. and 11:00 p.m.? **1.1m**

6 hours the	**1.7 metres** is less than	**1.2 metres** 60 miles	**1.1 metres** 70 miles
5 hours 80 miles	**3.4 metres** island	**2.8 metres** is more than	**1.8 metres** away

Clue 3: **The island is more than 70 miles away**

visit twinkl.com

Clue 4

Order each set of numbers from smallest to largest. Take the largest number in each set and colour it in the table below. Re-arrange the shaded words to find the final clue.

1.	2.6	1.84	1.8	1.805	2.06
	1.8	1.805	1.84	2.06	2.6
2.	1.1	1.2	2.1	1.19	2.2
	1.1	1.19	1.2	2.1	2.2
3.	$\frac{5}{8}$	$\frac{1}{2}$	$\frac{5}{6}$	$\frac{11}{24}$	$\frac{2}{3}$
	$\frac{11}{24}$	$\frac{1}{2}$	$\frac{5}{8}$	$\frac{2}{3}$	$\frac{5}{8}$
4.	56 235	56 181	56 824	65 455	56 881
	56181	56235	56824	56881	65455
5.	56.268	562.68	5.626	56 268	5626.8
	5.626	56.268	562.68	5626.8	56268

the south-west 2.06	**located in** $\frac{5}{6}$	**treasure caves** 2.2	**the north-east** 2.1
island's 2.6	**the south-east** $\frac{2}{3}$	**the north** 56 881	**the east** 5626.8
are 65 455	**the south** 1.84	**the north-west** 56 268	**the west** $\frac{5}{8}$

Clue 4: **The islands treasure caves are located in the north west**

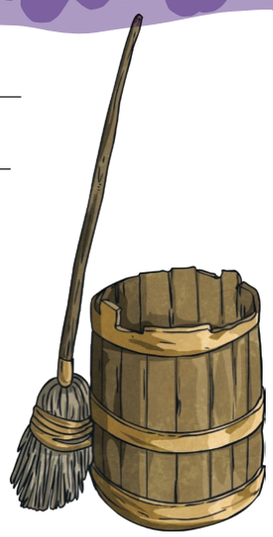

The treasure is on the ring of rocks island

visit twinkl.com